Addition

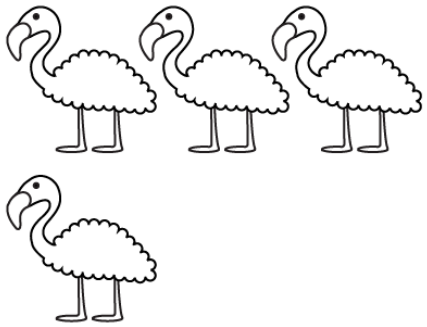	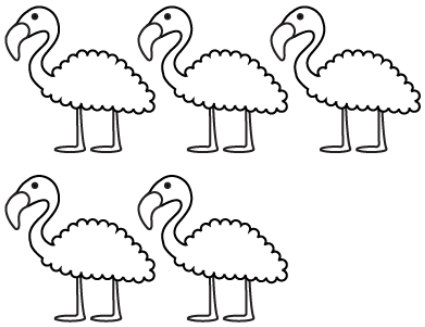	4+5=
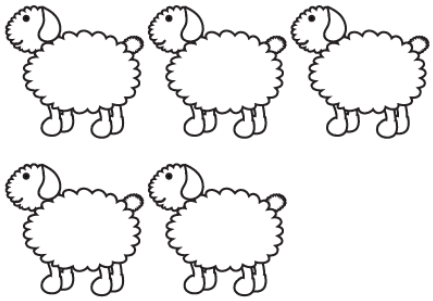	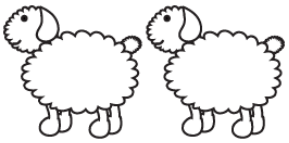	5+2=
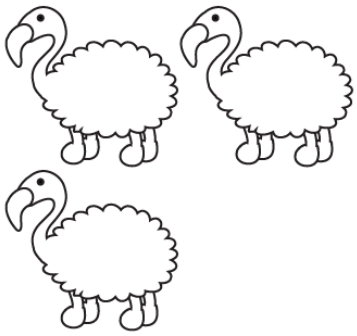	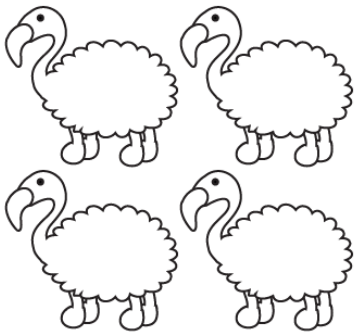	3+4=
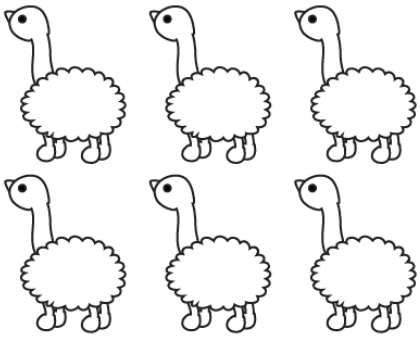	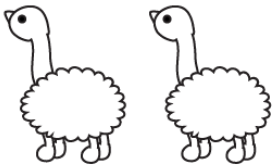	6+2=
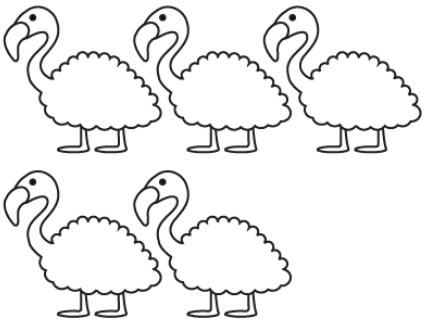	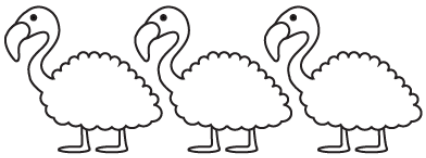	5+3=

Copyright © 2019 www.worksheetfun.com All rights reserved